I am working for

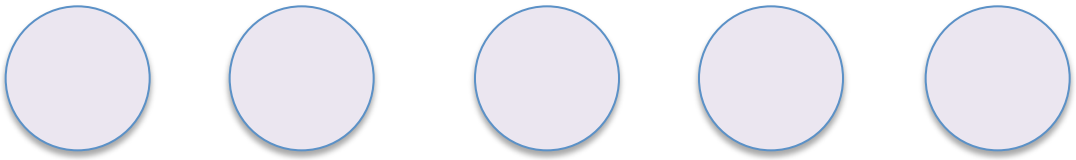

I am working for

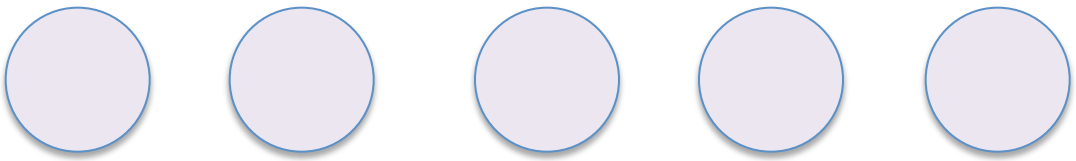

I am working for

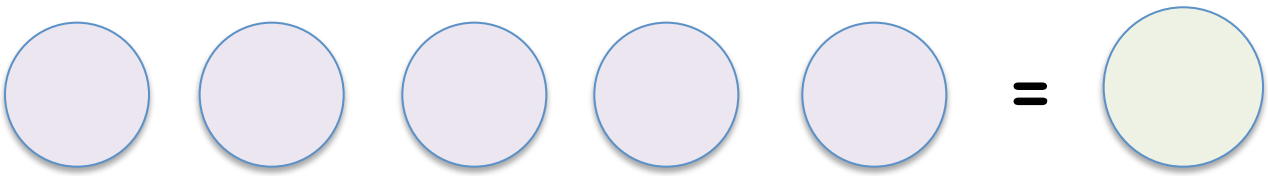

penny nickel

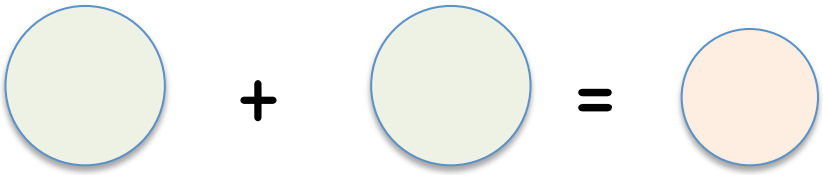

dime

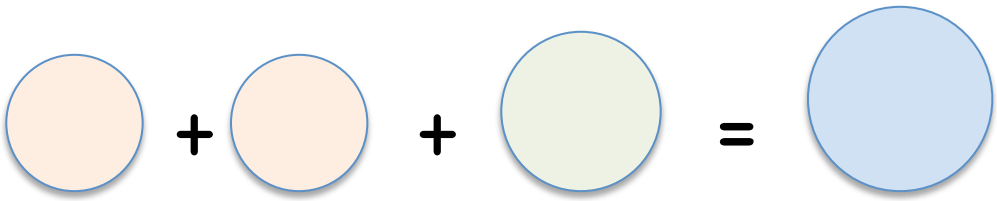

quarter

I am working for

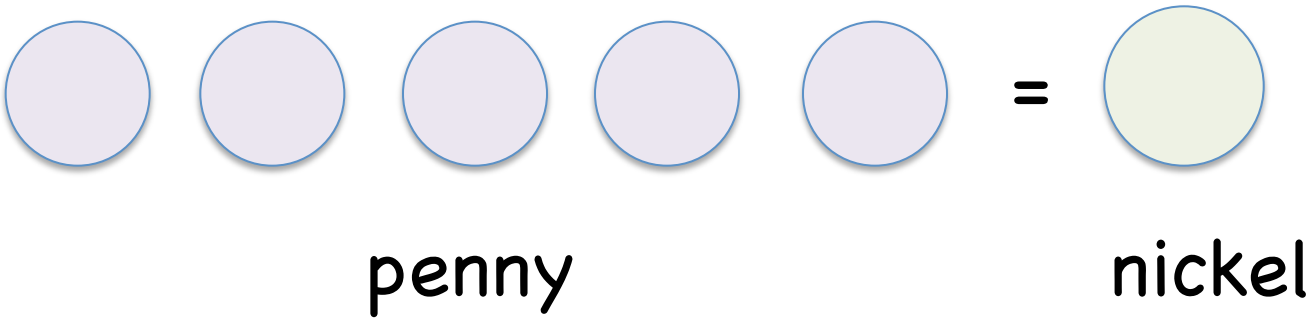

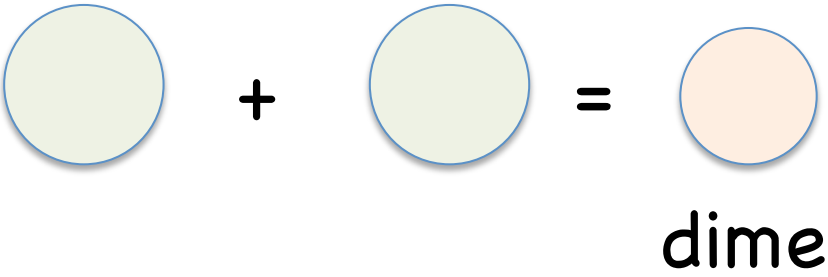

I am working for

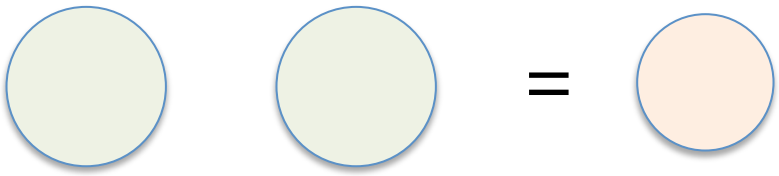

2 nickels = dime

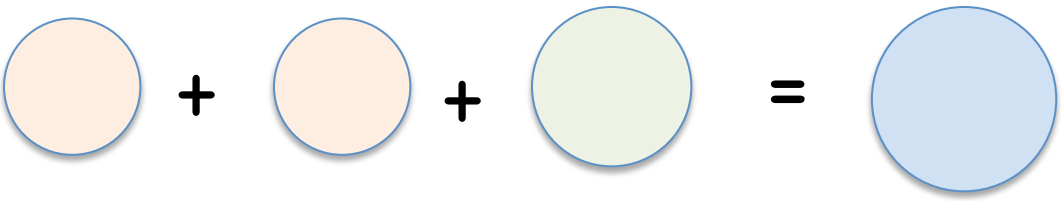

2 dimes + 1 nickel = 1 quarter

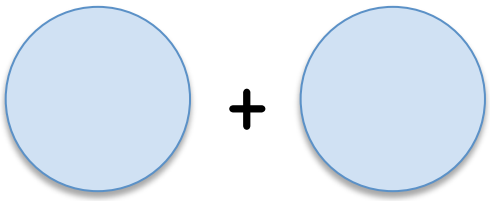

2 quarters = 50¢

I am working for

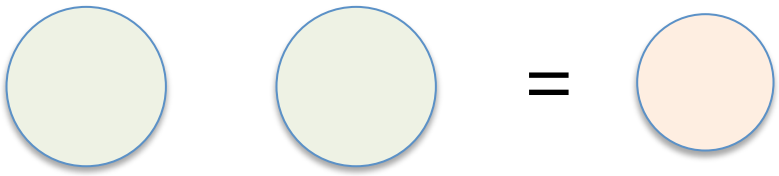

2 nickels 1 dime

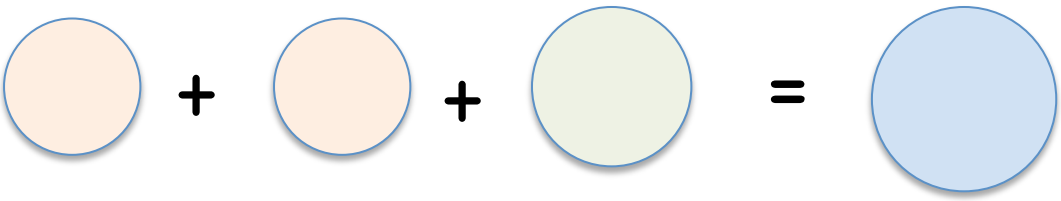

2 dimes 1 nickel 1 quarter

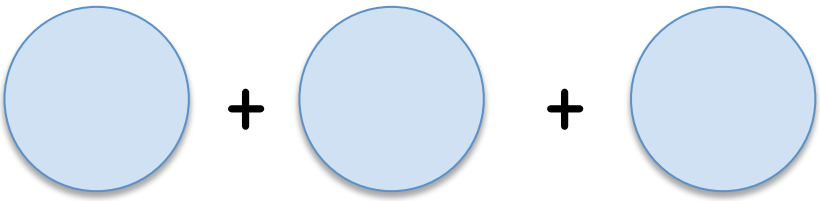

= 75¢

3 quarters

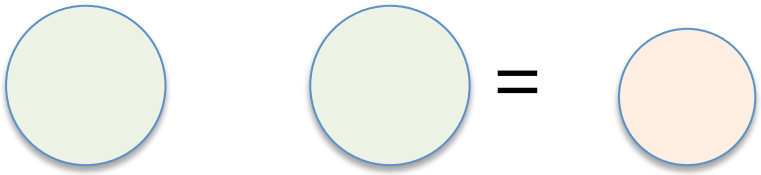

I am working for

I am working for

=

2 nickels 1 dime

I am working for

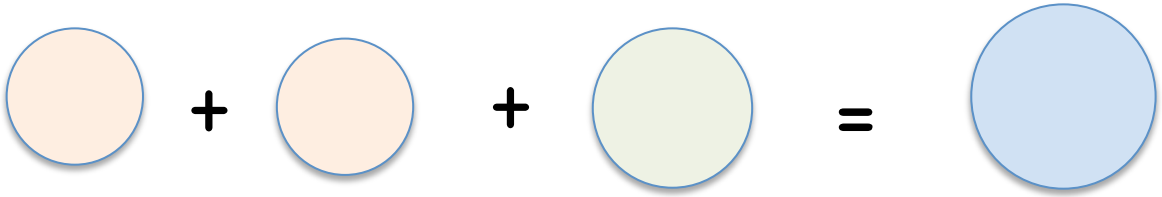

2 dimes 1 nickel 1 quarter

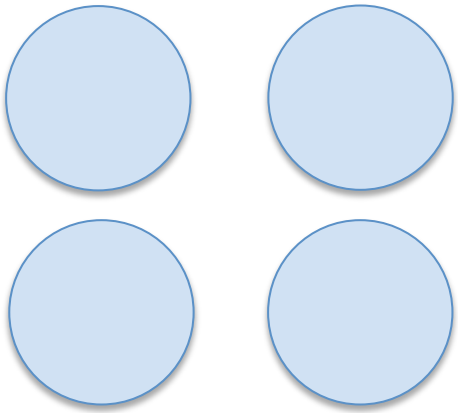

=

4 quarters

1 dollar